Print in black and white or color.

Name _____ Date _____

More or Fewer: Skill 1-1H

Numbers 1 through 10

Directions: Write how many and circle the set that is more.

1.

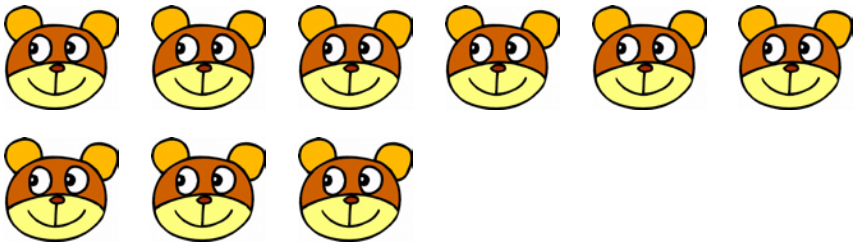

_____

_____

2.

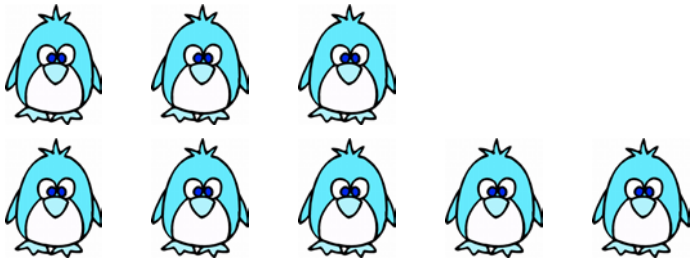

_____

_____

3.

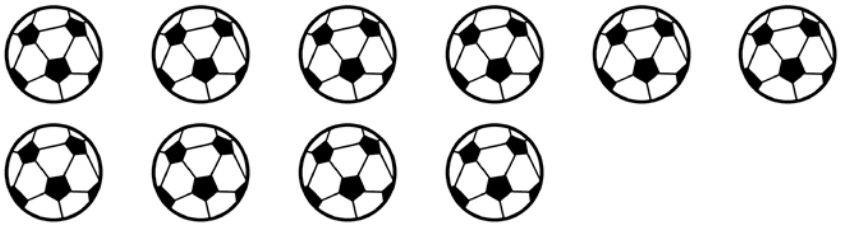

_____

_____

4.

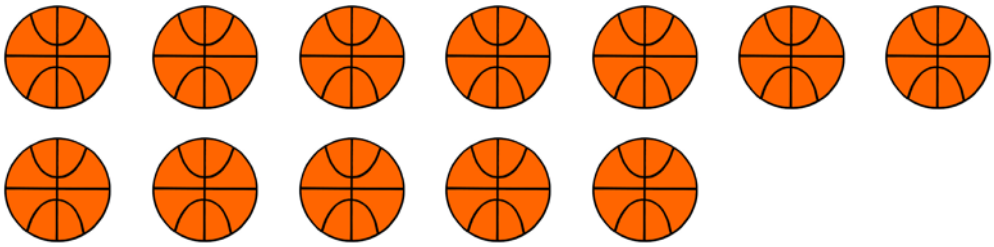

_____

_____

5.

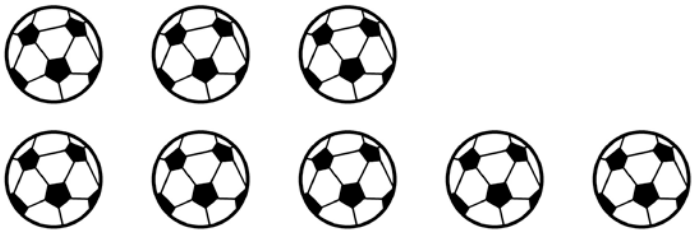

_____

_____

Copyright © FreeMathProgram.com All rights reserved.

More or Fewer: Skill 1-1H

Numbers 1 through 10

Directions: Write how many and circle the set that is more.

6.

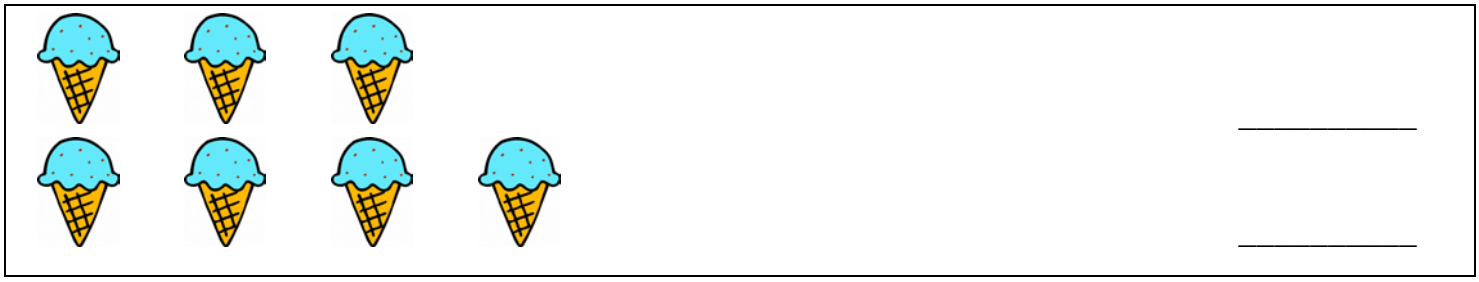

_____

_____

7.

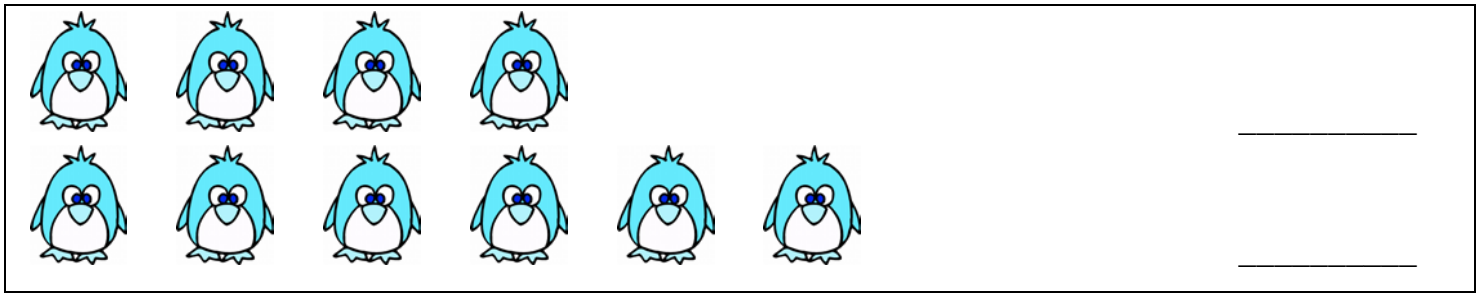

_____

_____

8.

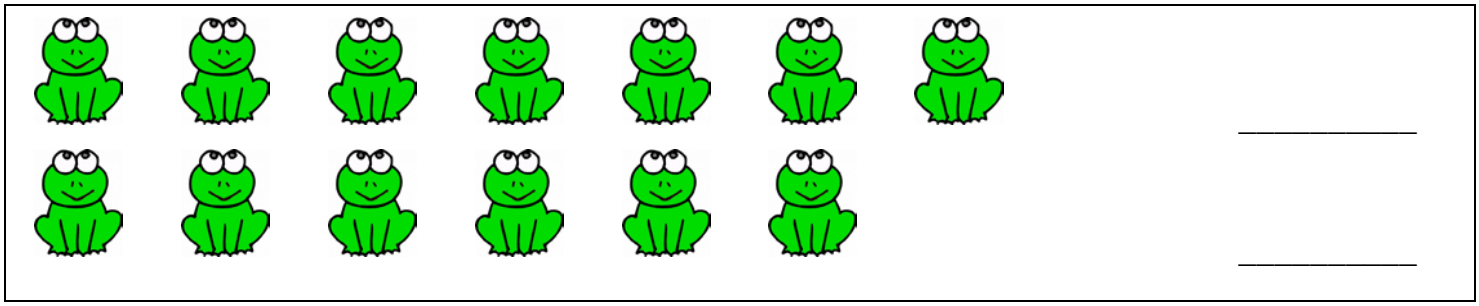

_____

_____

9.

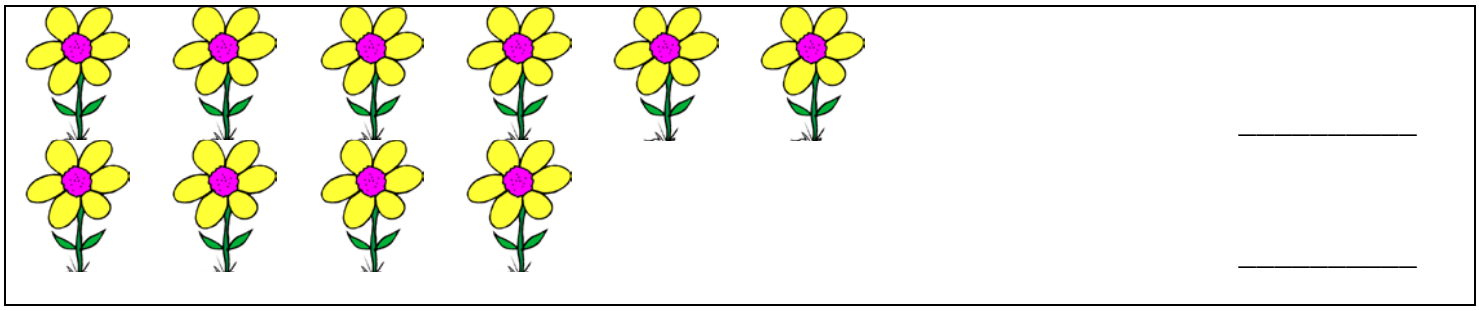

_____

_____

10.

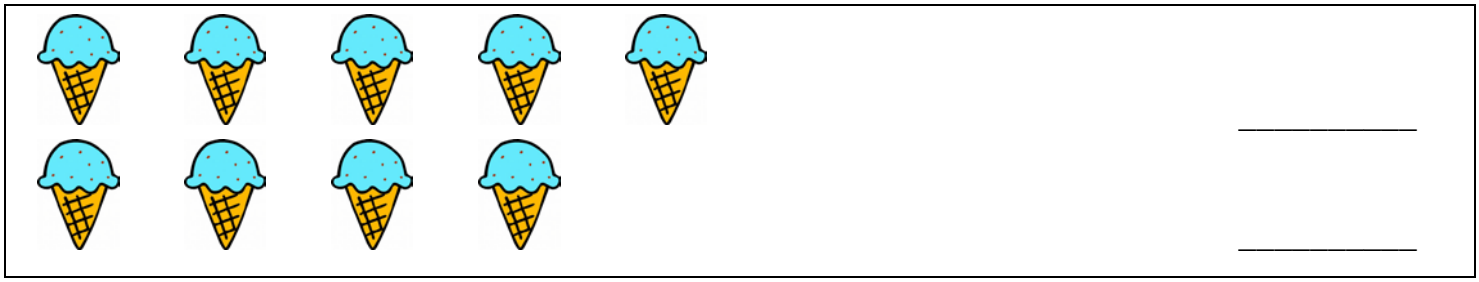

_____

_____

Copyright © FreeMathProgram.com All rights reserved.

More or Fewer: Skill 1-1H

Numbers 1 through 10

Directions: Write how many and circle the set that is more.

11.

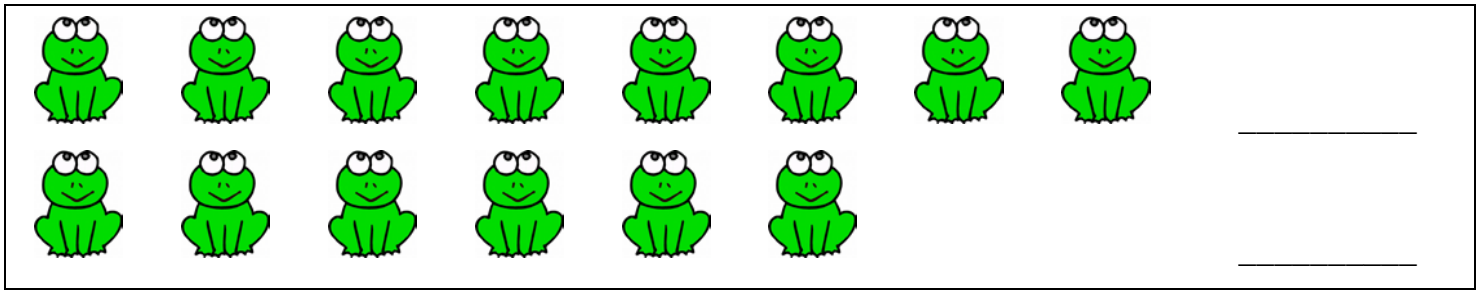

_____

_____

12.

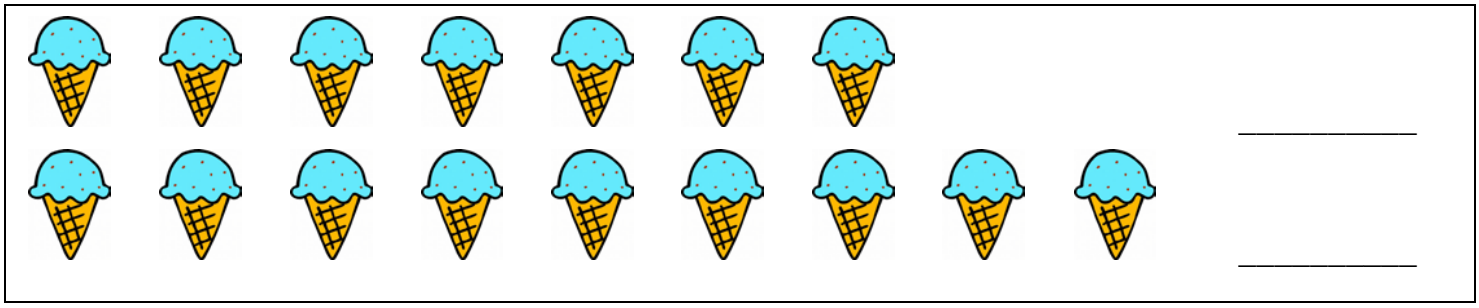

_____

_____

13.

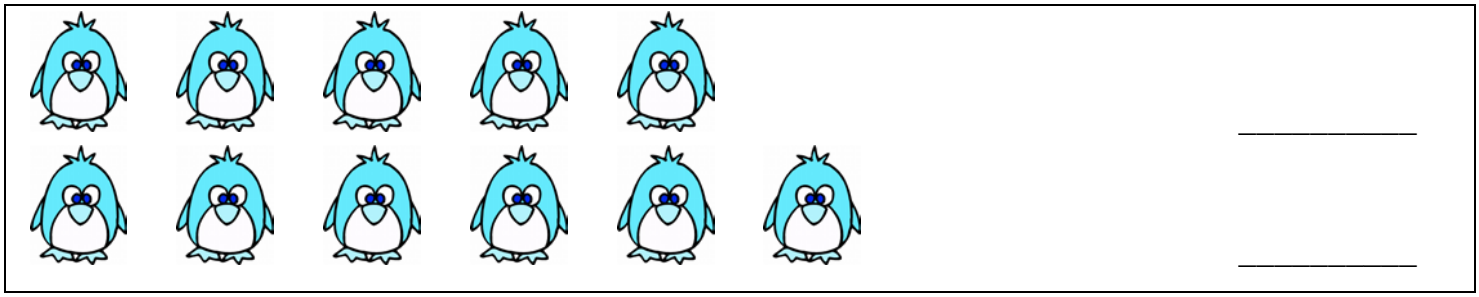

_____

_____

14.

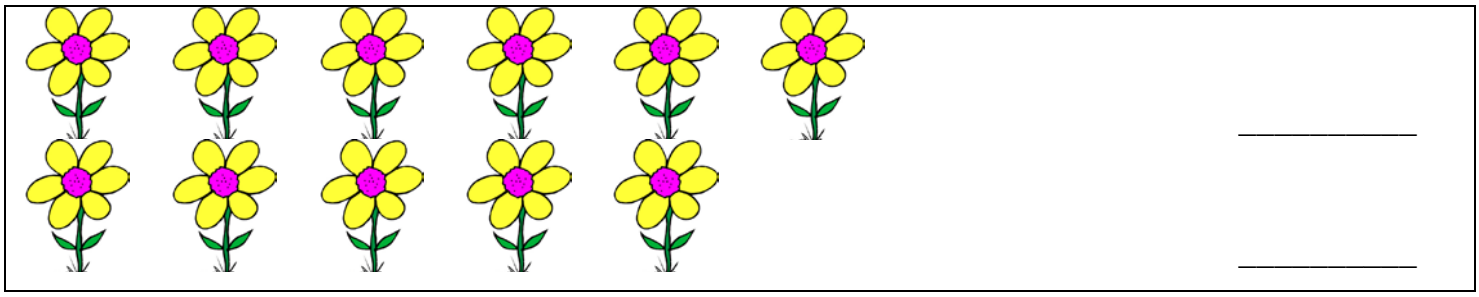

_____

_____

15.

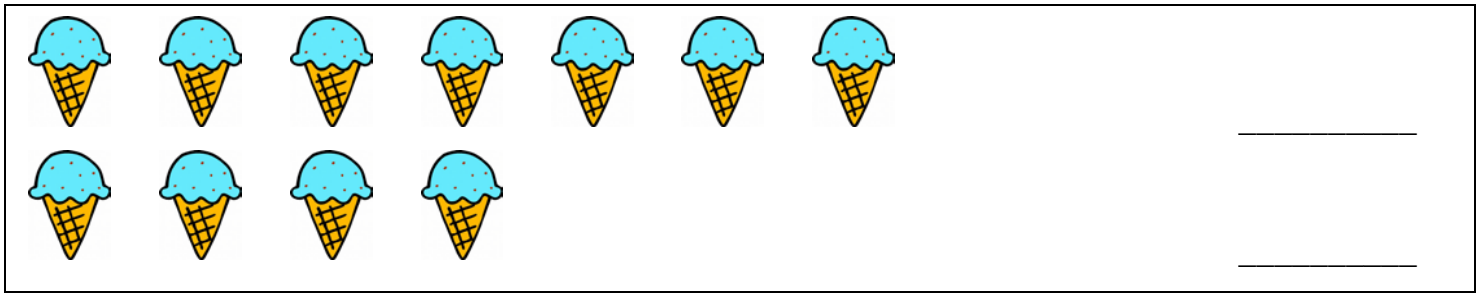

_____

_____

Copyright © FreeMathProgram.com All rights reserved.

More or Fewer: Skill 1-1H

Numbers 1 through 10

Directions: Write how many and circle the set that is more.

16.

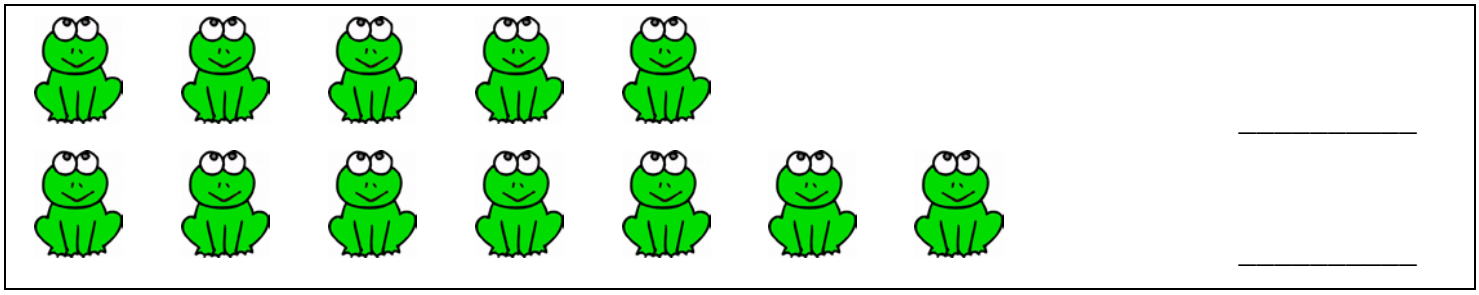

_____

_____

17.

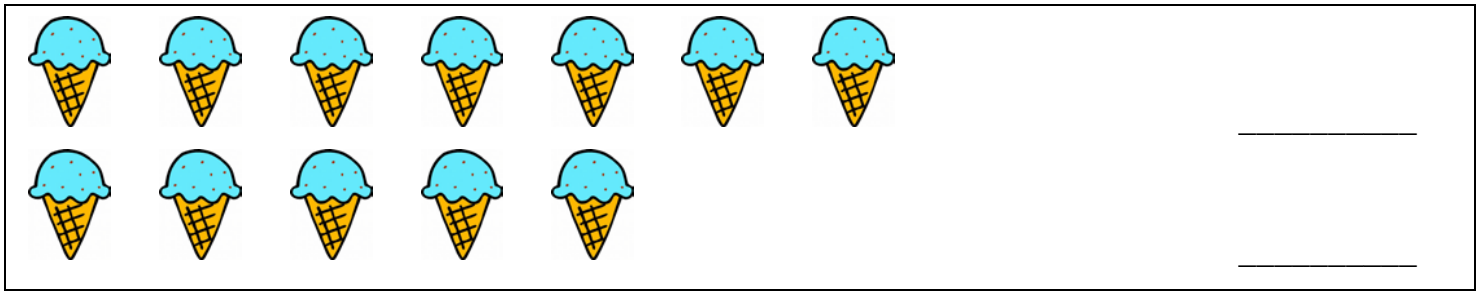

_____

_____

18.

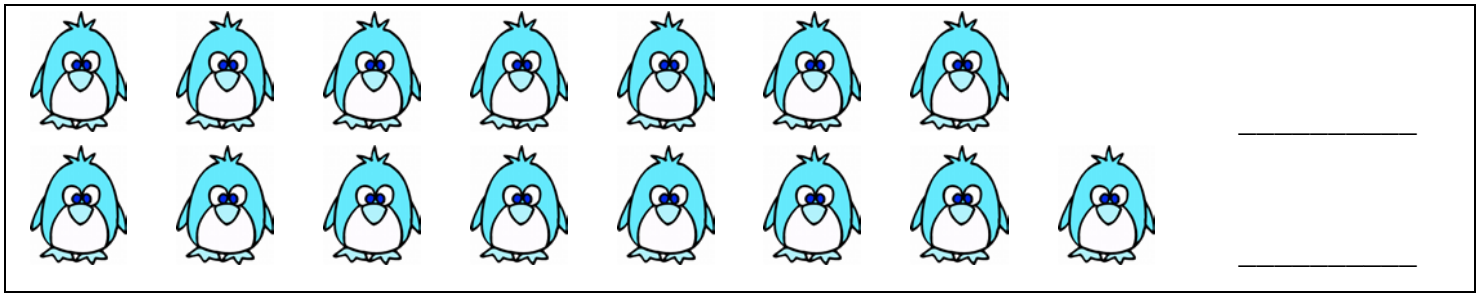

_____

_____

19.

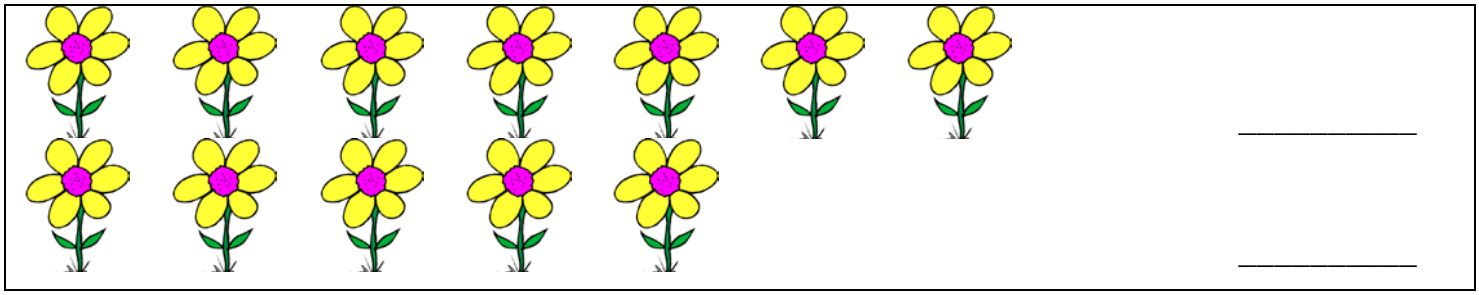

_____

_____

20.

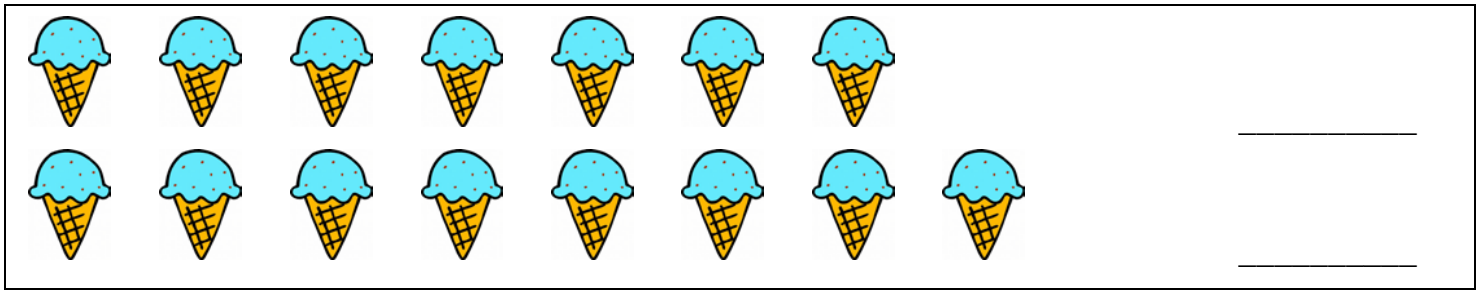

_____

_____

Copyright © FreeMathProgram.com All rights reserved.

Answer Key 1-1H

1. 6 more 3	**2.** 3 5 more	**3.** 6 more 4	**4.** 7 more 5	**5.** 3 5 more

6. 3 4 more	**7.** 4 6 more	**8.** 7 more 6	**9.** 6 more 4	**10.** 5 more 4

11. 8 more 6	**12.** 7 9 more	**13.** 5 6 more	**14.** 6 more 5	**15.** 7 more 4

16. 5 7 more	**17.** 7 more 5	**18.** 7 8 more	**19.** 7 more 5	**20.** 7 8 more