Print in black and white or color.

Name _____ Date _____

More or Fewer: Skill 1-1I

Numbers 1 through 10

Directions: Write how many and circle the set that is fewer.

1.

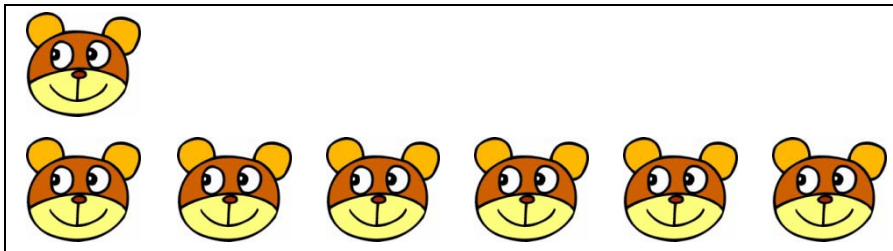

_____

_____

2.

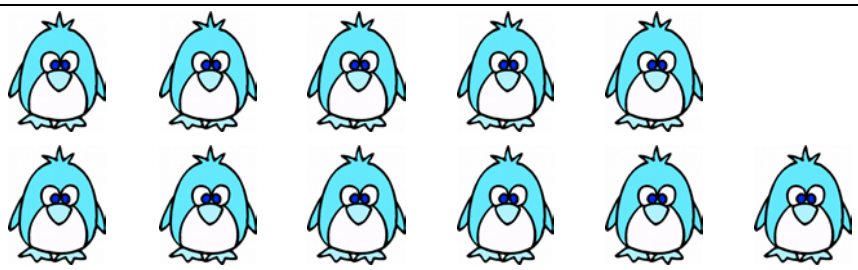

_____

_____

3.

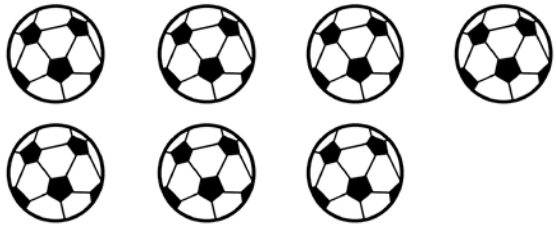

_____

_____

4.

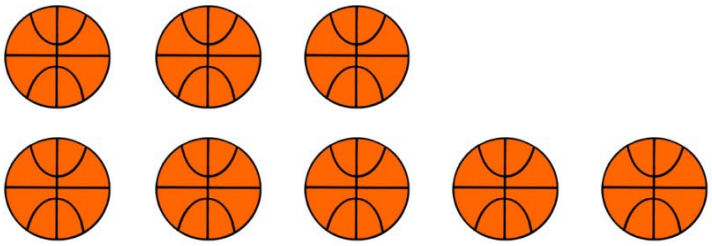

_____

_____

5.

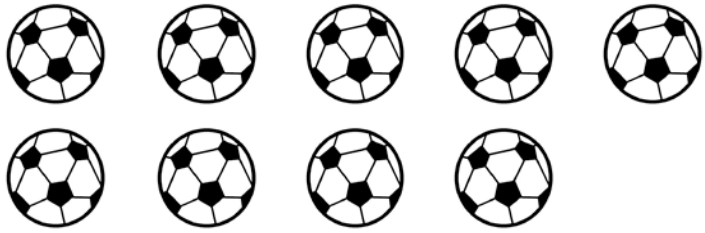

_____

_____

Copyright © FreeMathProgram.com All rights reserved.

More or Fewer: Skill 1-1I

Numbers 1 through 10

Directions: Write how many and circle the set that is fewer.

6.

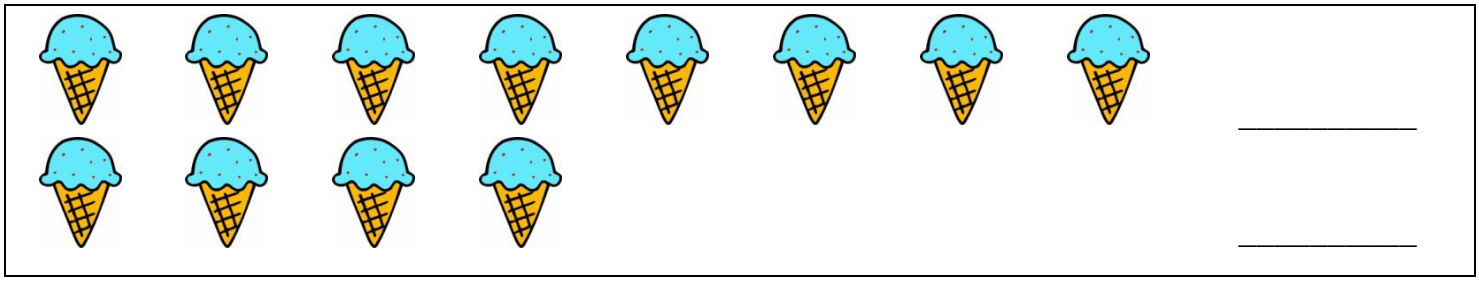

_____

_____

7.

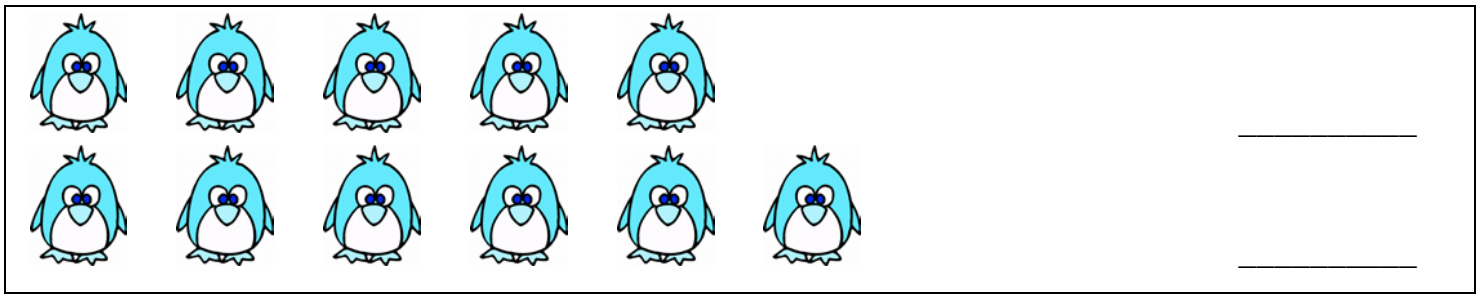

_____

_____

8.

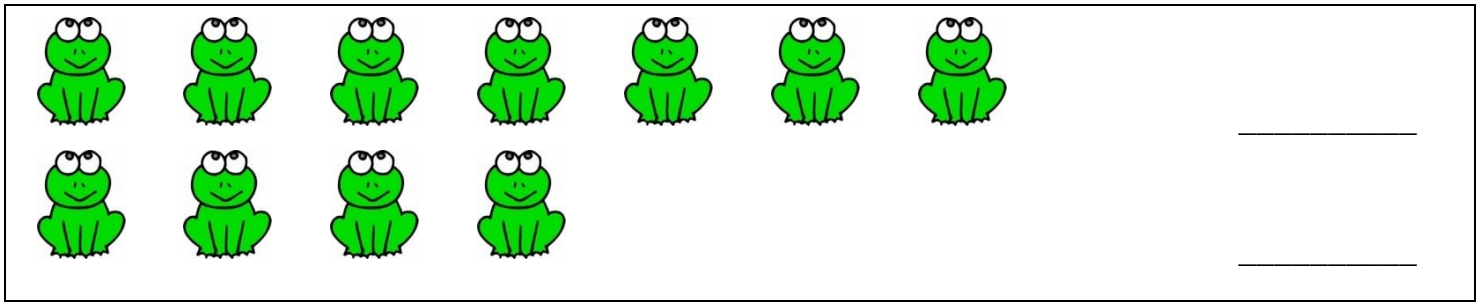

_____

_____

9.

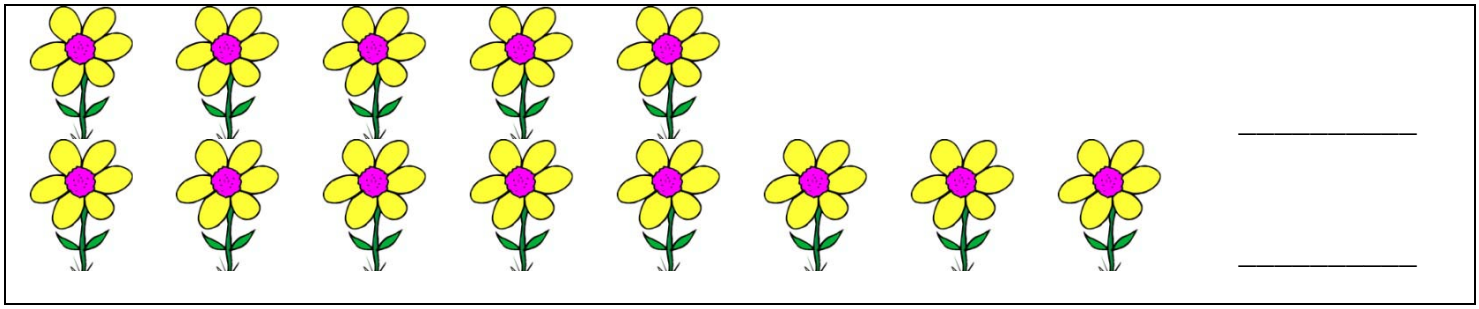

_____

_____

10.

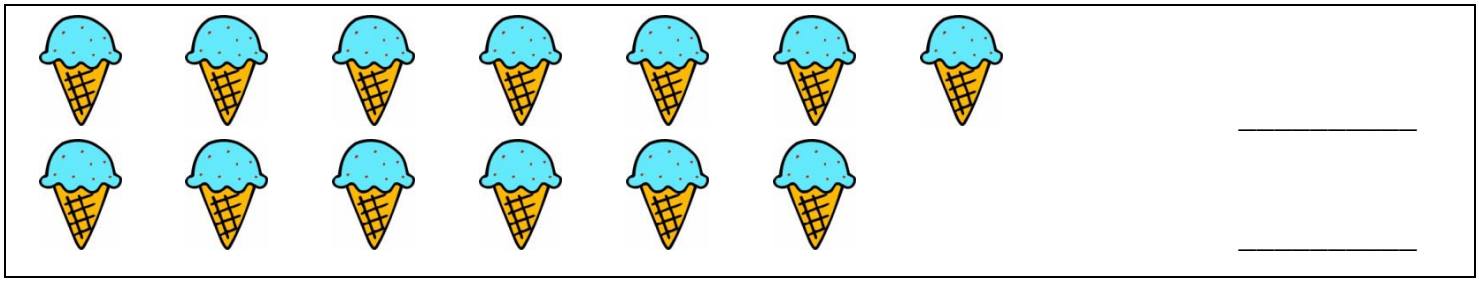

_____

_____

Copyright © FreeMathProgram.com All rights reserved.

More or Fewer: Skill 1-1I

Numbers 1 through 10

Directions: Write how many and circle the set that is fewer.

11.

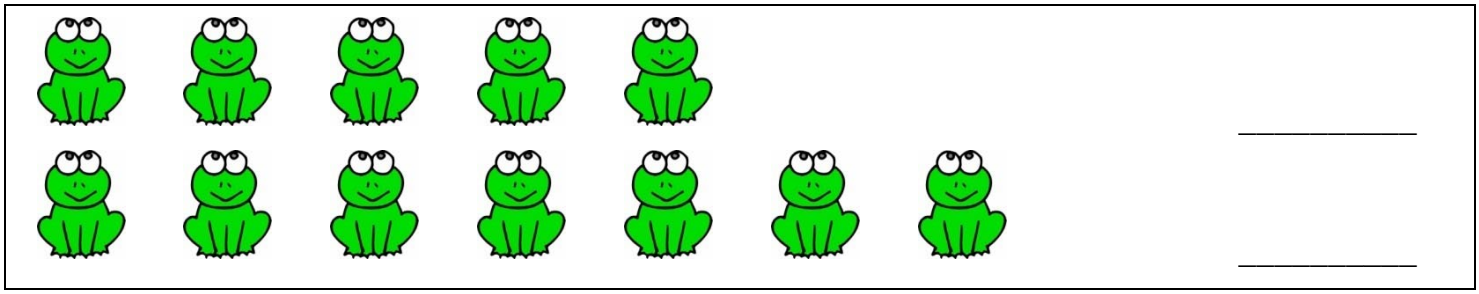

_____

_____

12.

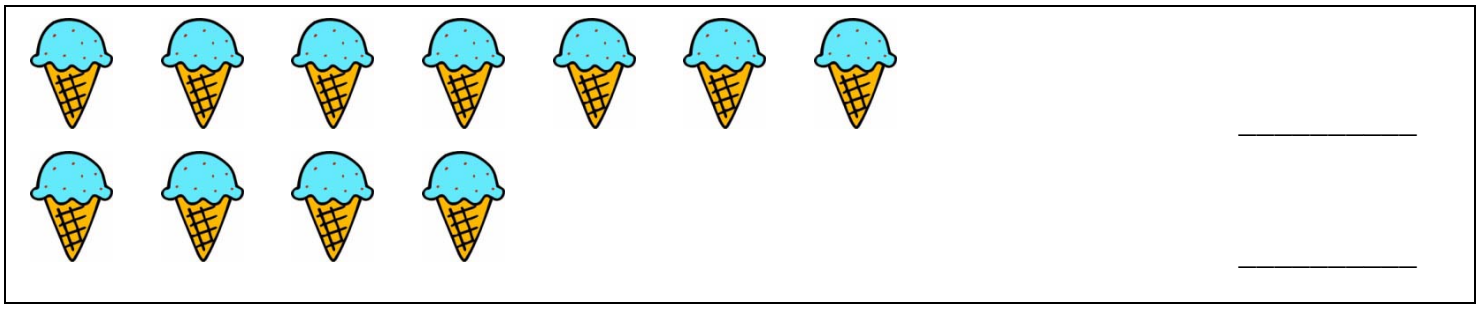

_____

_____

13.

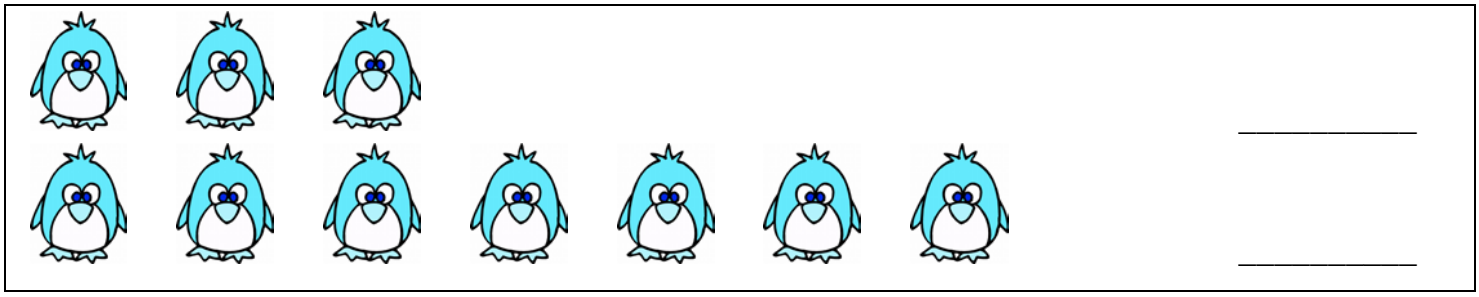

_____

_____

14.

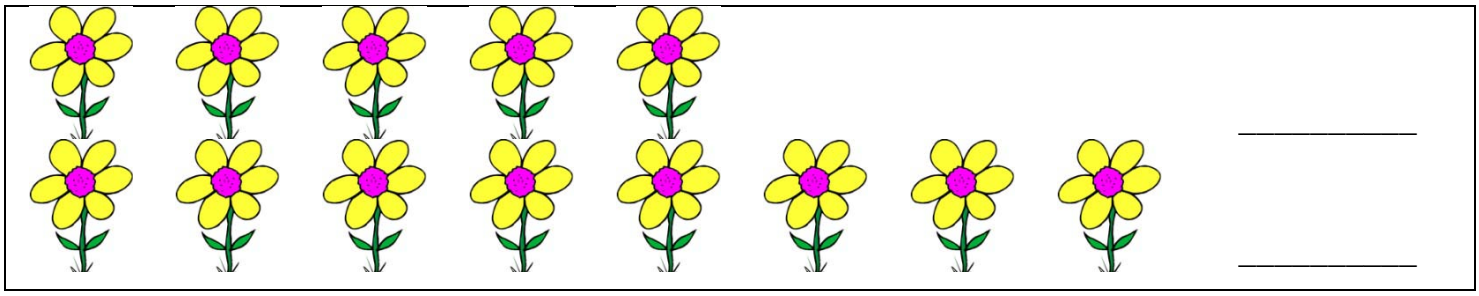

_____

_____

15.

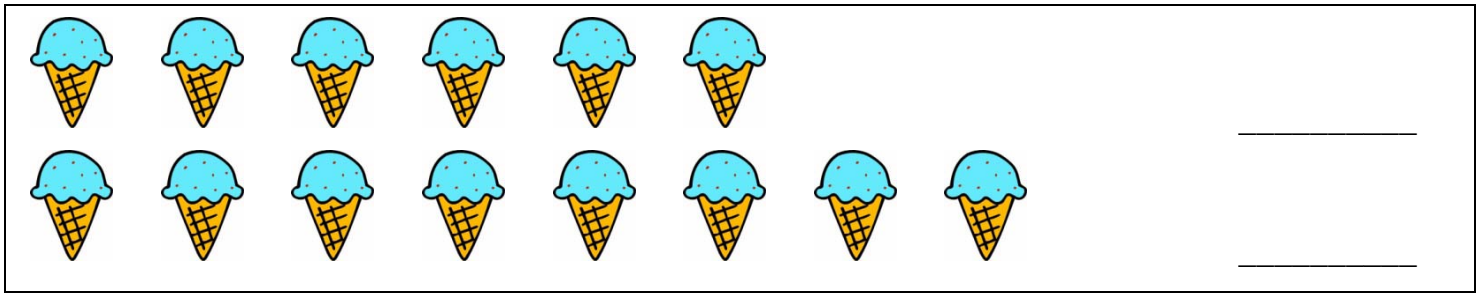

_____

_____

Copyright © FreeMathProgram.com All rights reserved.

More or Fewer: Skill 1-1I

Numbers 1 through 10

Directions: Write how many and circle the set that is fewer.

16.

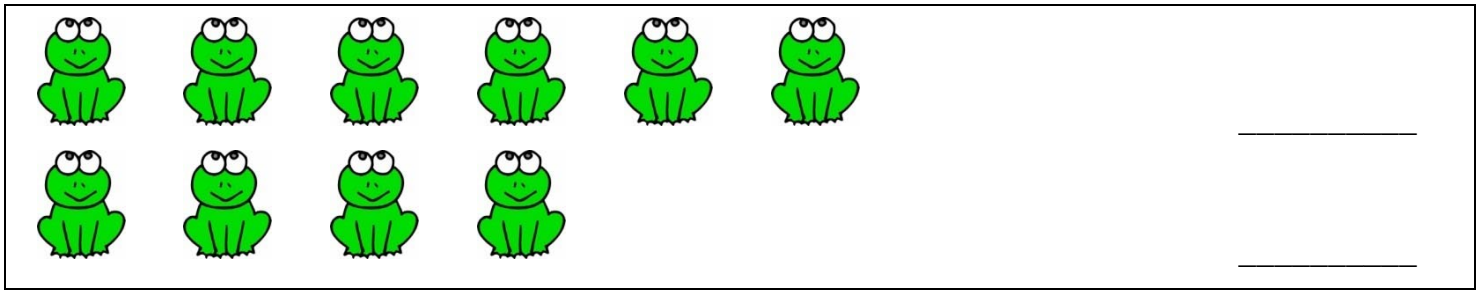

_____

_____

17.

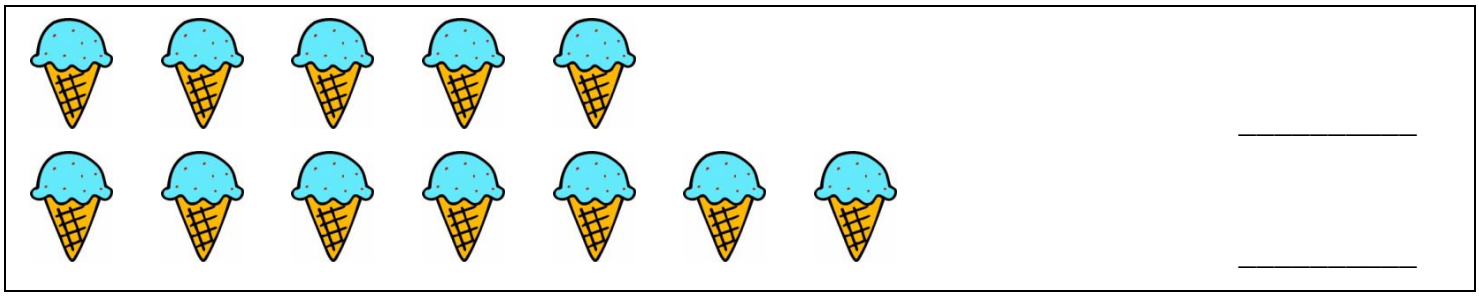

_____

_____

18.

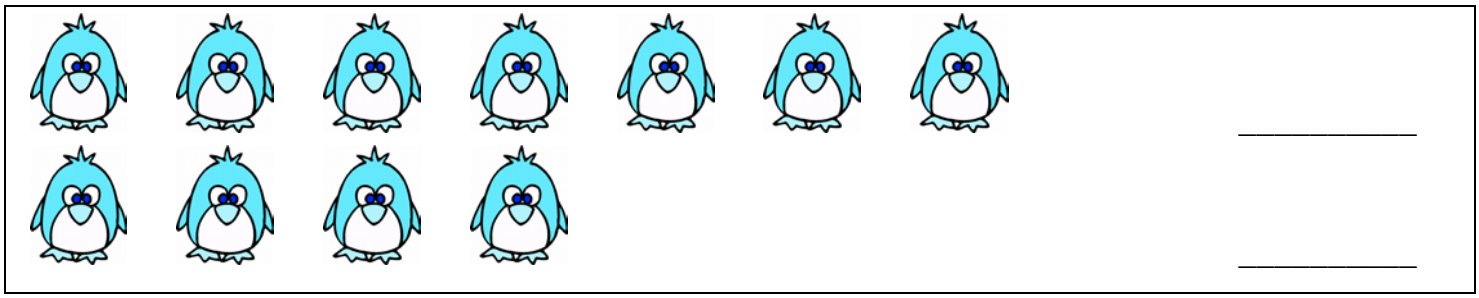

_____

_____

19.

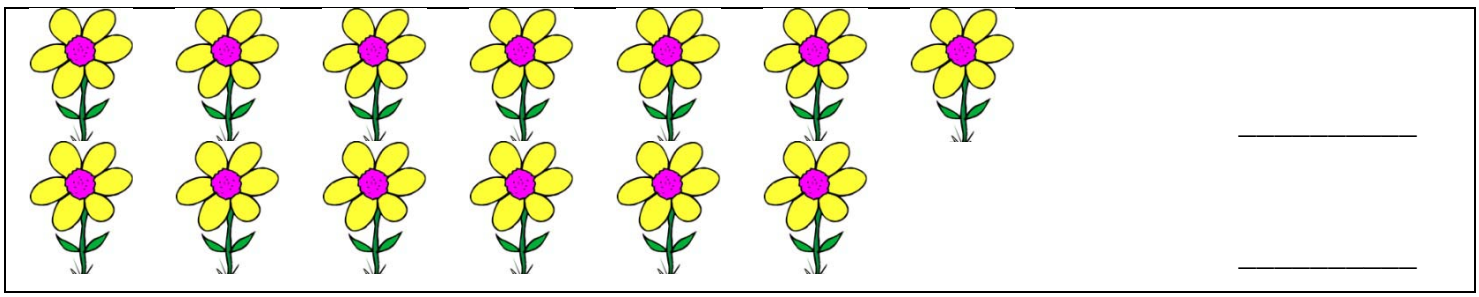

_____

_____

20.

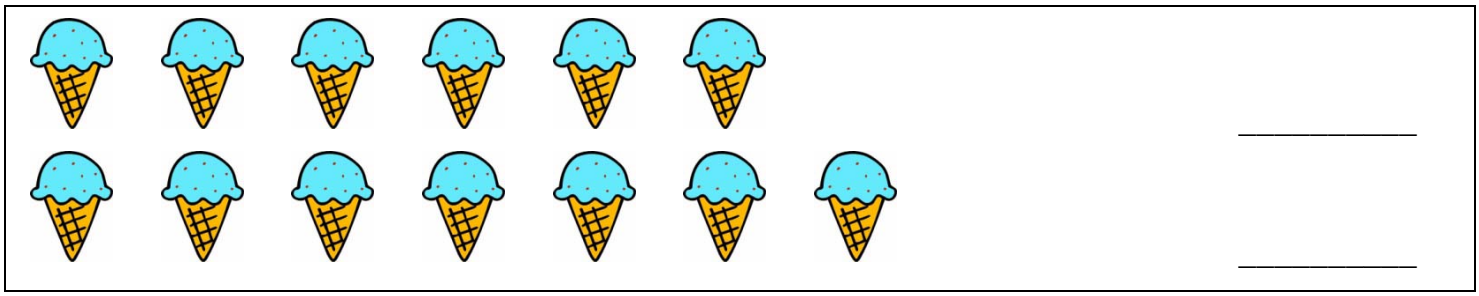

_____

_____

Copyright © FreeMathProgram.com All rights reserved.

Answer Key 1-1I

1. 1 fewer 6	**2.** 5 fewer 6	**3.** 4 3 fewer	**4.** 3 fewer 5	**5.** 5 4 fewer

6. 8 4 fewer	**7.** 5 fewer 6	**8.** 7 4 fewer	**9.** 5 fewer 8	**10.** 7 6 fewer

11. 5 fewer 7	**12.** 7 4 fewer	**13.** 3 fewer 7	**14.** 5 fewer 8	**15.** 6 fewer 8

16. 6 4 fewer	**17.** 5 fewer 7	**18.** 7 4 fewer	**19.** 7 6 fewer	**20.** 6 fewer 7