Name _____ Date _____

Bar Graphs

Skill 1- 8D

Make a Bar Graph

Directions: Look at the first line in the tally table. There are 5 tally marks. Write the number 5 under the word “total”. Continue until the table is complete. Now color the bar graph using the tally table. The first line is colored for you. Color the rest of the bar graph.

1.

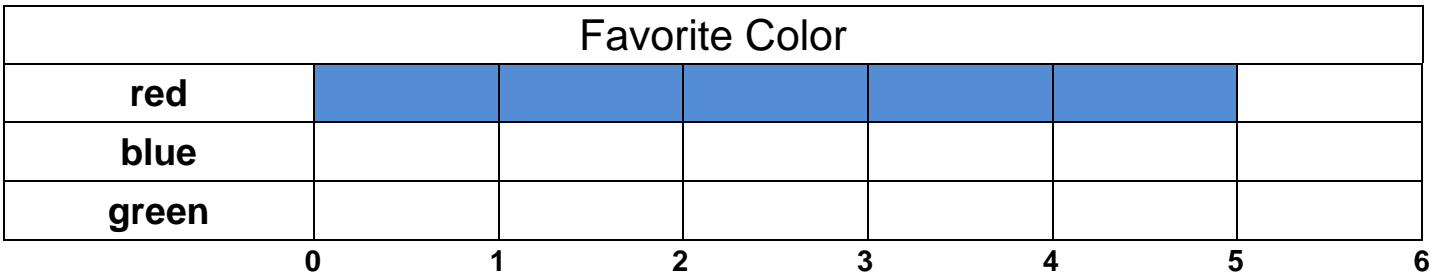

Favorite Color		Total
red	𝍸	
blue	|||	
green	𝍸 |	

2.

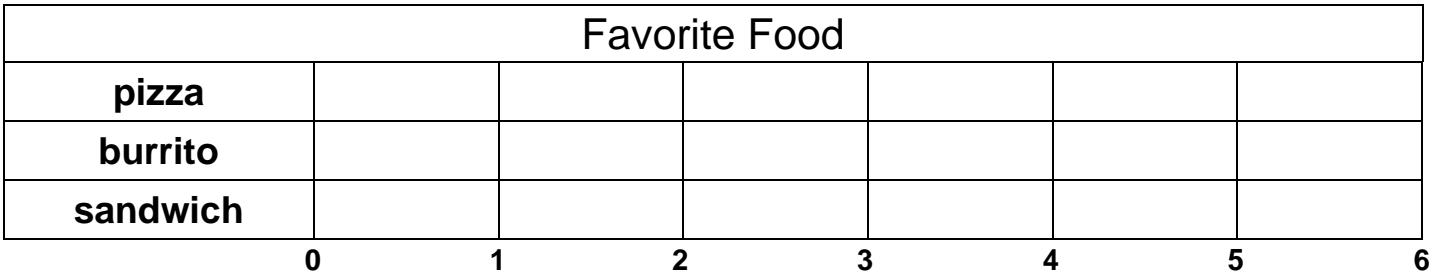

Favorite Food		Total
pizza	𝍸 |	
burrito	||||	
sandwich	𝍸	

Copyright © FreeMathProgram.com All rights reserved.

Bar Graphs

Skill 1- 8D

Make a Bar Graph

Directions: Complete the tally table. Use the tally table to complete the bar graph.

3.

Favorite Team		Total
Lions	||	
Dolphins	~~||||~~	
Jets	|||	

Favorite Team						
Lions						
Dolphins						
Jets						
	0	**1**	**2**	**3**	**4**	**5**	**6**

4.

Favorite Pet		Total
lizard	|	
dog	~~||||~~ |	
cat	||||	

Favorite Pet						
lizard						
dog						
cat						
	0	**1**	**2**	**3**	**4**	**5**	**6**

Copyright © FreeMathProgram.com All rights reserved.

Bar Graphs

Skill 1- 8D

Make a Bar Graph

Directions: Complete the tally table. Use the tally table to complete the bar graph.

5.

Favorite Ride		Total
car	III	
bus	卌	
train	卌 I	

Favorite Ride						
car						
bus						
train						
	0	**1**	**2**	**3**	**4**	**5**	**6**

6.

Favorite Snack		Total
chips	II	
cookies	III	
carrot sticks	卌 I	

Favorite Snack						
chips						
cookies						
carrot sticks						
	0	**1**	**2**	**3**	**4**	**5**	**6**

Copyright © FreeMathProgram.com All rights reserved.

Bar Graphs

Skill 1- 8D

Make a Bar Graph

Directions: Complete the tally table. Use the tally table to complete the bar graph.

7.

Favorite Sport		Total
basketball	||||	
baseball	~~||||~~ |	
football	~~||||~~	

Favorite Sport						
basketball						
baseball						
football						
	0	**1**	**2**	**3**	**4**	**5**	**6**

8.

Favorite Activity		Total
ride bikes	~~||||~~	
swim	|||	
walk	|	

Favorite Activity						
ride bikes						
swim						
walk						
	0	**1**	**2**	**3**	**4**	**5**	**6**

Copyright © FreeMathProgram.com All rights reserved.

Answer Key
Skill 1- 8D

1.

Favorite Color		Total
red	𝍸	5
blue	|||	3
green	𝍸 |	6

Favorite Color						
red						
blue						
green						
	0	1	2	3	4	5	6

2.

Favorite Food		Total
pizza	𝍸 |	6
burrito	||||	4
sandwich	𝍸	5

Favorite Food						
pizza						
burrito						
sandwich						
	0	1	2	3	4	5	6

3.

Favorite Team		Total
Lions	||	2
Dolphins	𝍸	**5**
Jets	|||	**3**

Favorite Team						
Lions						
Dolphins						
Jets						
	0	**1**	**2**	**3**	**4**	**5**	**6**

4.

Favorite Pet		Total
lizard	|	1
dog	𝍸 |	**6**
cat	||||	**4**

Favorite Pet						
lizard						
dog						
cat						
	0	**1**	**2**	**3**	**4**	**5**	**6**

Copyright © FreeMathProgram.com All rights reserved.

Answer Key
Skill 1- 8D

5.

Favorite Ride		Total
car		3
bus		5
train		6

Favorite Ride						
car						
bus						
train						
	0	1	2	3	4	5	6

6.

Favorite Snack		Total
chips		2
cookies		3
carrot sticks		6

Favorite Snack						
chips						
cookies						
carrot sticks						
	0	1	2	3	4	5	6

7.

Favorite Sport		Total
basketball		4
baseball		6
football		5

Favorite Sport						
basketball						
baseball						
football						
	0	1	2	3	4	5	6

8.

Favorite Activity		Total
ride bikes		5
swim		3
walk		1

Favorite Activity						
ride bikes						
swim						
walk						
	0	1	2	3	4	5	6

Copyright © FreeMathProgram.com All rights reserved.