Name _____ Date _____

Money

Skill 1-21B

Pennies

Directions: Count the coins. Write the amount and the cent symbol on the price tag. The first one is done for you as an example.

1.

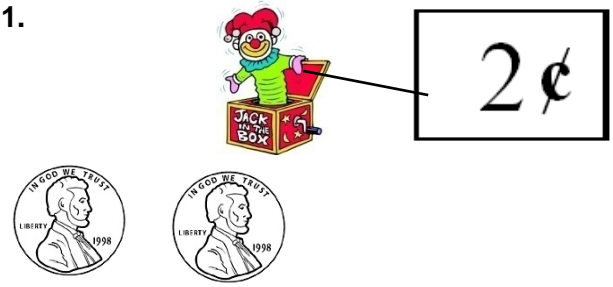

2.

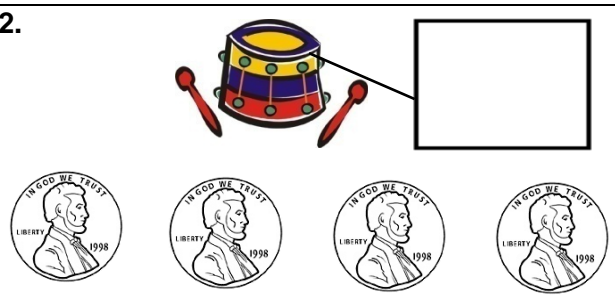

3.

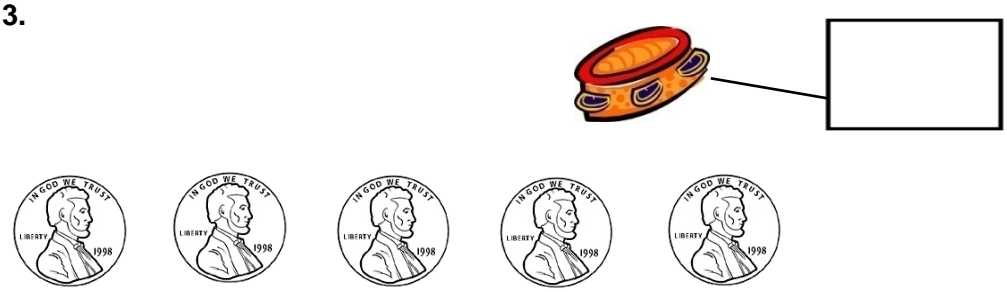

4.

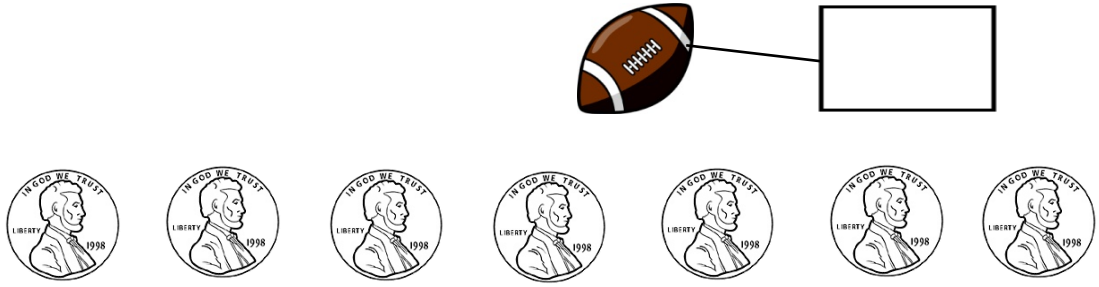

5.

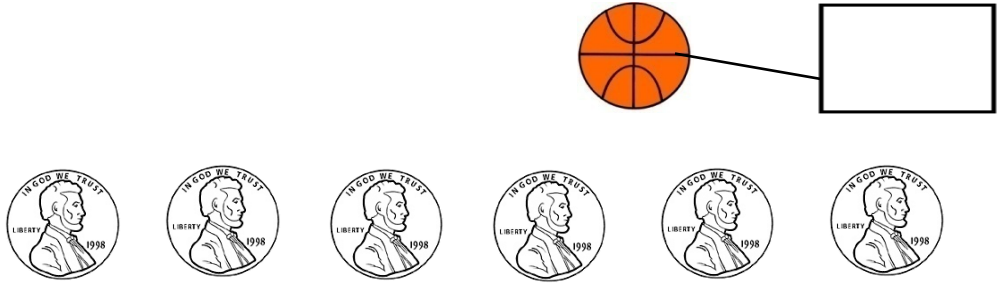

Copyright © freemathprogram.com All rights reserved.

Money

Skill 1-21B

Pennies

Directions: Count the coins. Write the amount and the cent symbol on the price tag.

6.

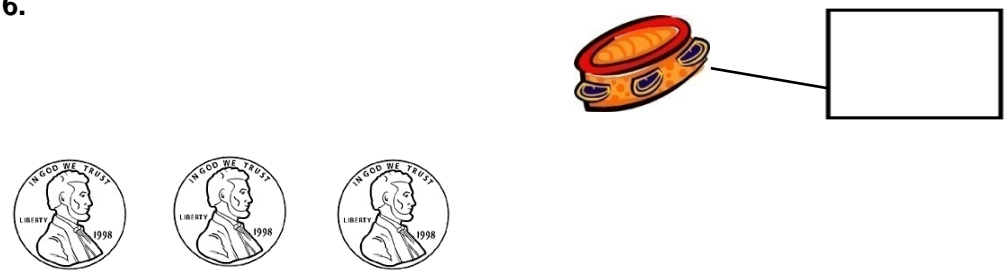

7.

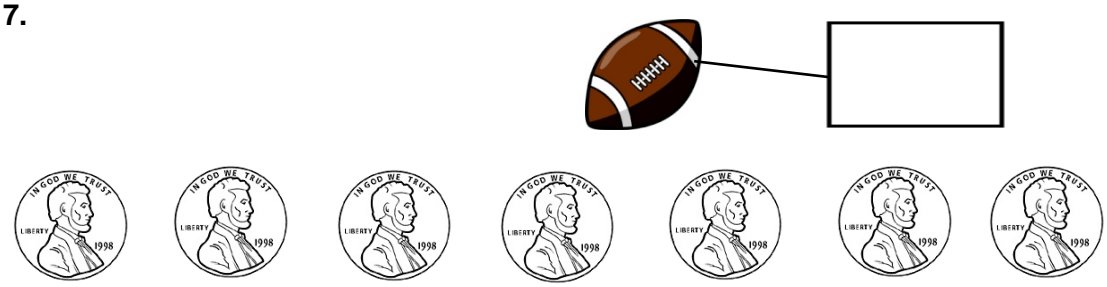

8.

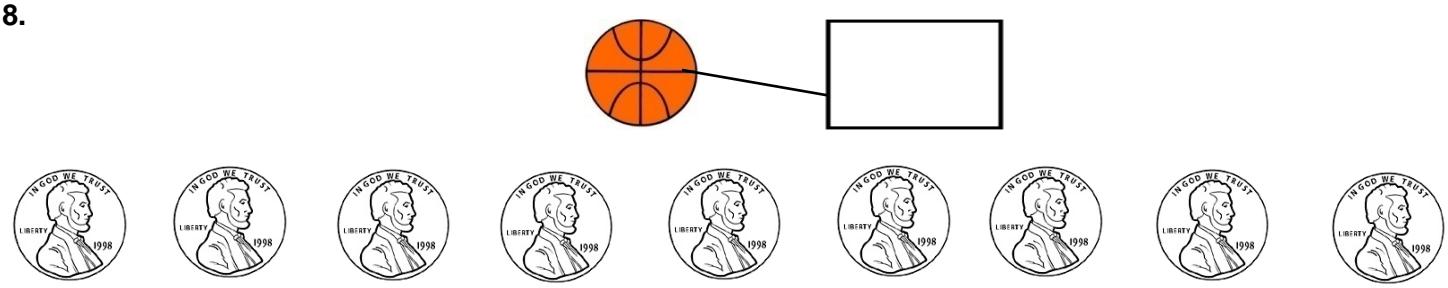

9.

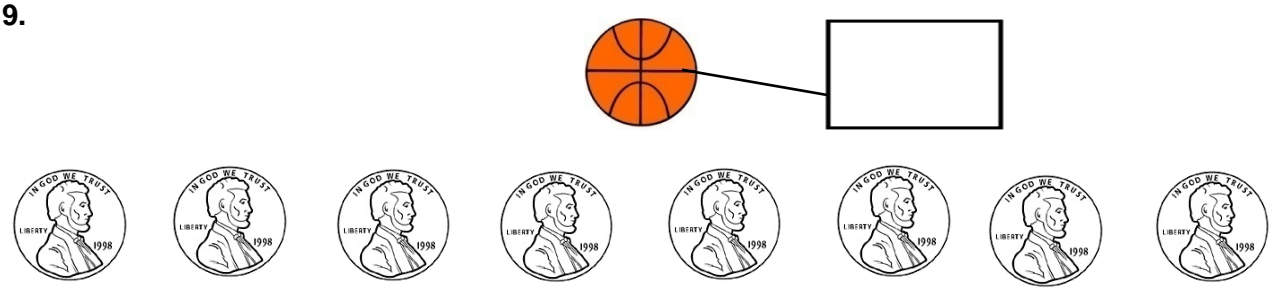

Copyright © freemathprogram.com All rights reserved.

Answer Key
Skill 1-21B

Pg 1

1. 2¢ **2**. 4¢ **3**. 5¢ **4**. 7¢ **5**. 6¢

Pg 2

6. 3¢ **7.** 7¢ **8.** 9¢ **9.** 8¢

Copyright © freemathprogram.com All rights reserved.