Name _____ Date _____

Money

Skill 1- 21D

Nickels and Pennies

Directions: Count the coins. Write the amount on the price tag. Be sure to write the ¢ symbol.

Example

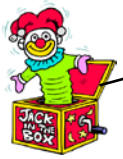

6¢

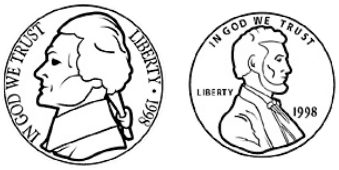

1.

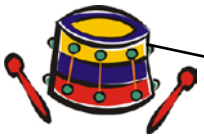

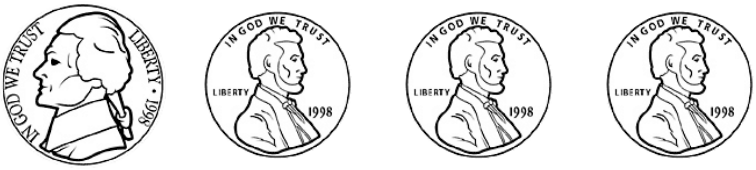

2.

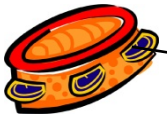

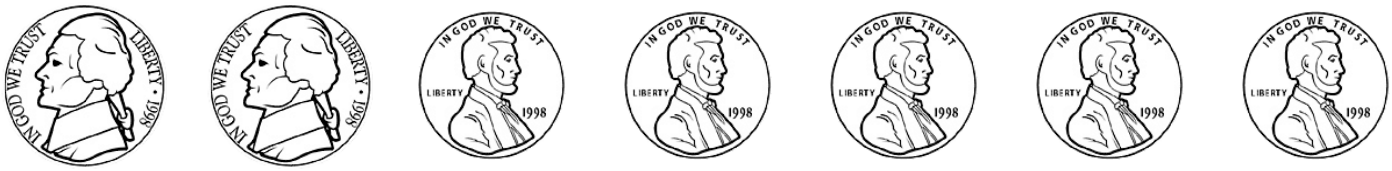

3.

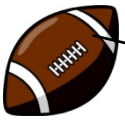

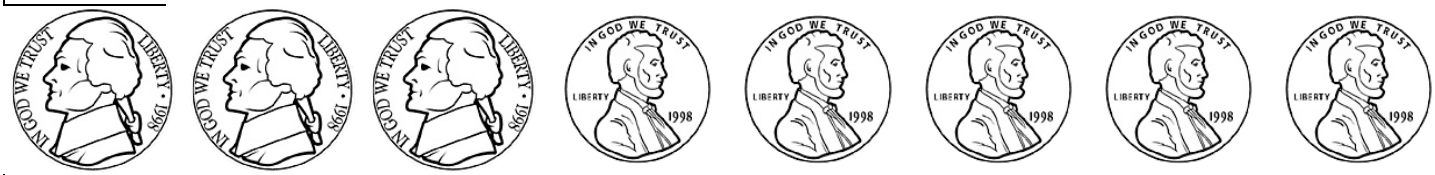

4.

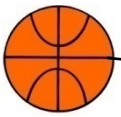

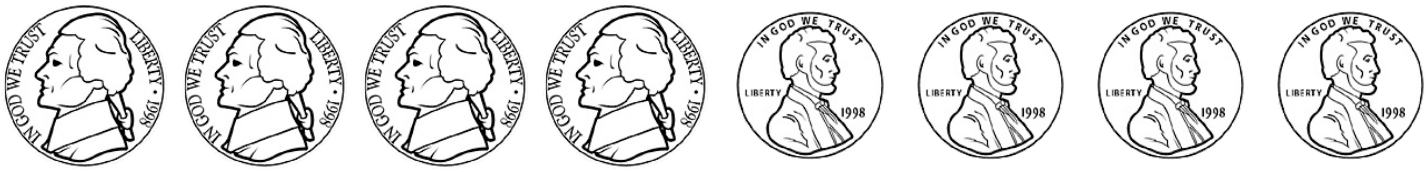

Copyright © freemathprogram.com All rights reserved.

Money

Skill 1- 21D

Nickels and Pennies

Directions: Count the coins. Write the amount on the price tag. Be sure to write the ¢ symbol.

5.

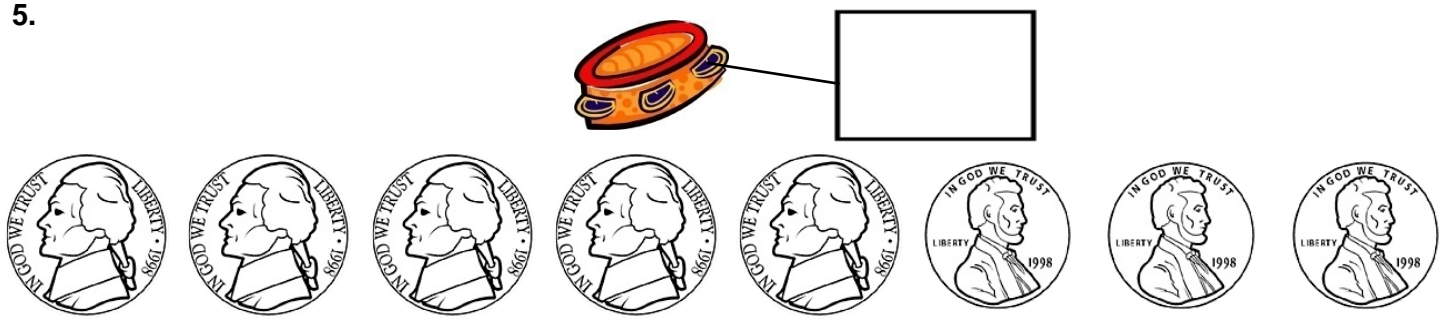

6.

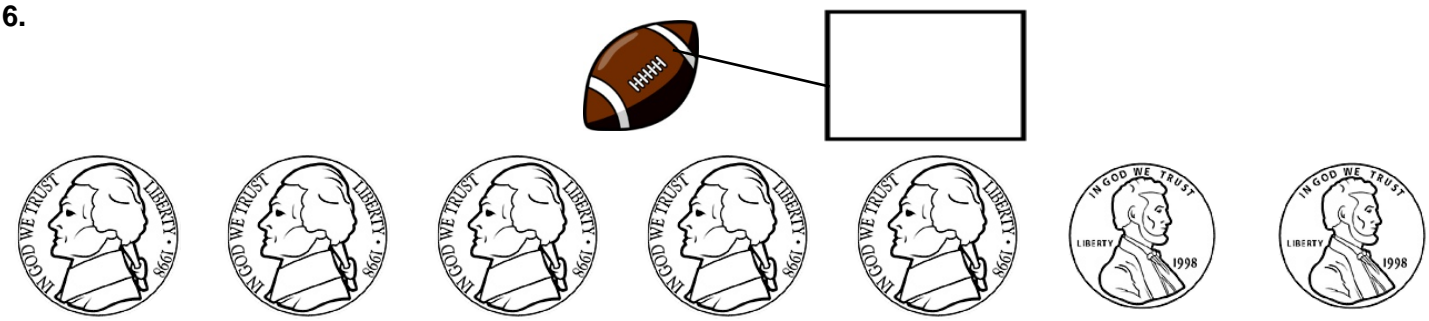

7.

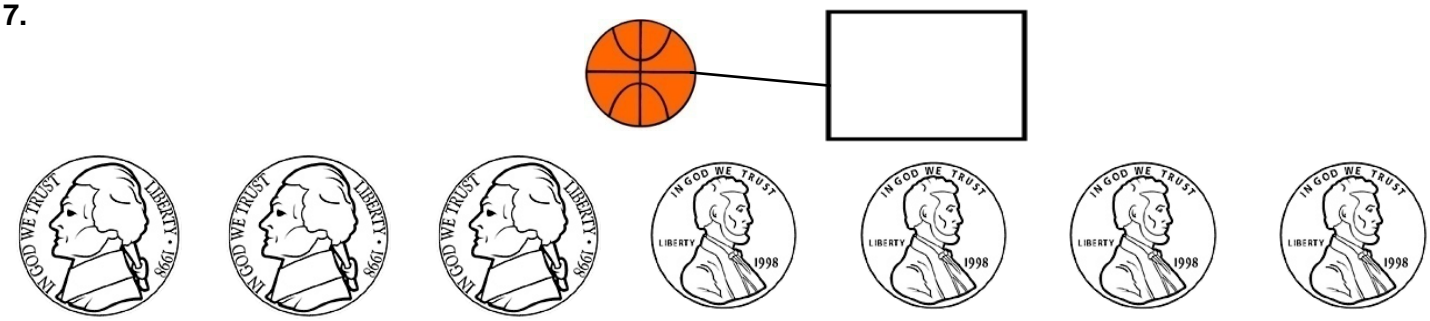

8.

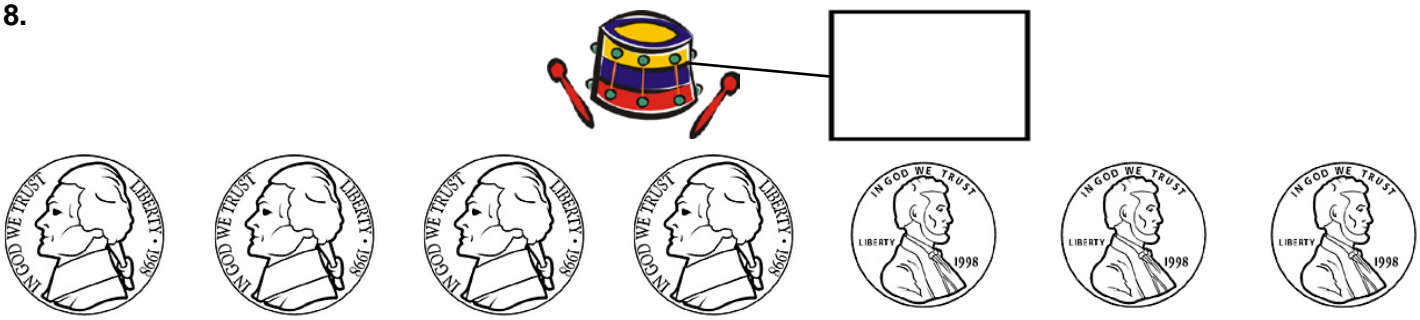

Copyright © freemathprogram.com All rights reserved.

Answer Key
Skill 1-21D

Pg 1

1. 8¢ **2**. 15¢ **3**. 20¢ **4**. 24¢

Pg 2

5. 28¢ **6.** 27¢ **7.** 19¢ **8.** 23¢

Copyright © freemathprogram.com All rights reserved.