Name _____ Date _____

Measurement

Skill 1- 24C

Length in Centimeters

Directions: Write the number of centimeters.

1.

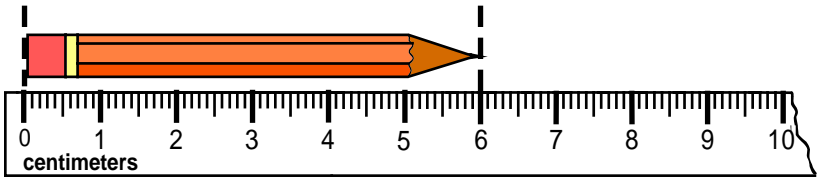

_____ centimeters long

2.

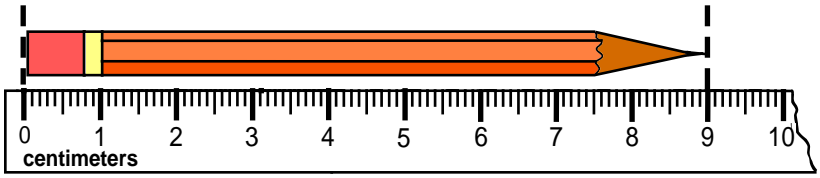

_____ centimeters long

3.

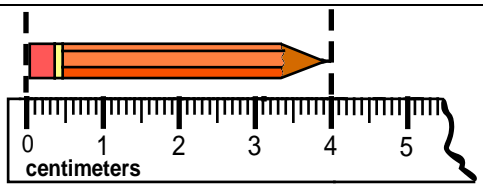

_____ centimeters long

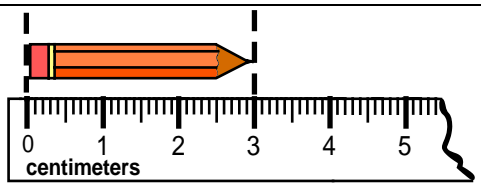

_____ centimeters long

4.

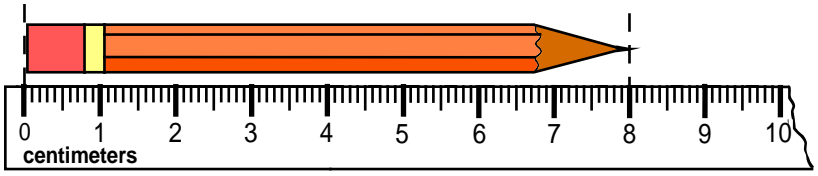

_____ centimeters long

5.

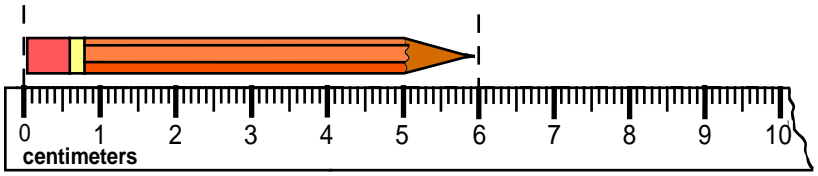

_____ centimeters long

Copyright © freemathprogram.com All rights reserved.

Measurement

Skill 1- 24C

Length in Centimeters

Directions: Write the number of centimeters.

6.

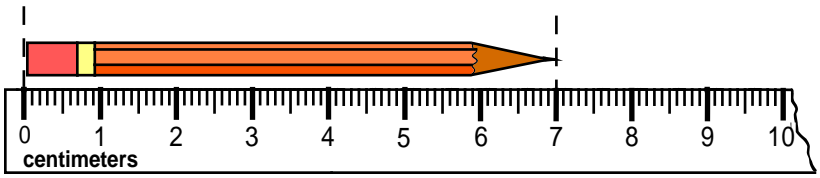

_____ centimeters long

7.

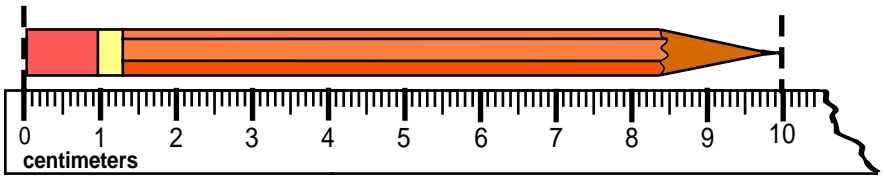

_____ centimeters long

8.

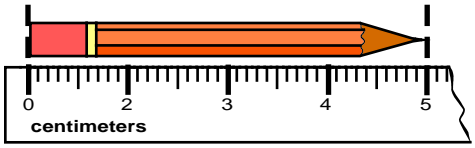

_____ centimeters long

9.

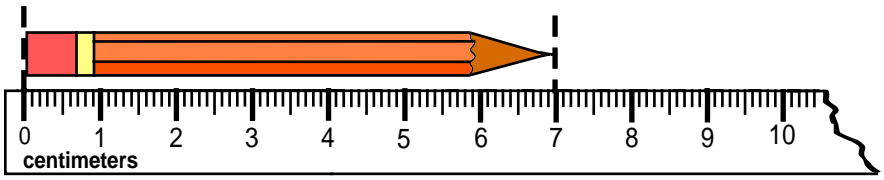

_____ centimeters long

10.

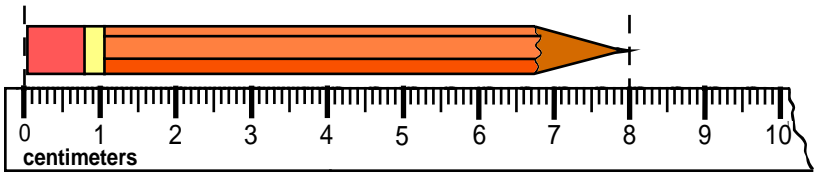

_____ centimeters long

Copyright © freemathprogram.com All rights reserved.

Measurement
Skill 1- 24C

Pg 1

1. 6 centimeters long **2.** 9 centimeters long **3.** 4 centimeters long **4.** 3 centimeters long

5. 8 centimeters long **6.** 6 centimeters long

Pg 2

7. 7 centimeters long **8.** 10 centimeters long **9.** 5 centimeters long **10.** 7 centimeters long

11. 8 centimeters long

Copyright © freemathprogram.com All rights reserved.