Name _____ Date _____

Measurement

Skill 1- 25A

Nonstandard Units: Measuring with a 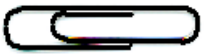 **.**

Directions: First, estimate how many paper clips long each pencil is. Then, use a paper clip to measure each pencil.

1.

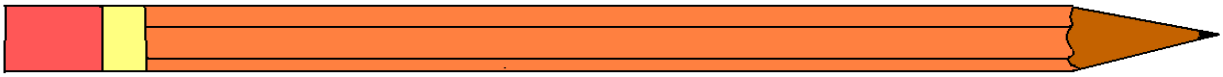

Estimate: about _____ paper clips Measure: about _____ paper clips

2.

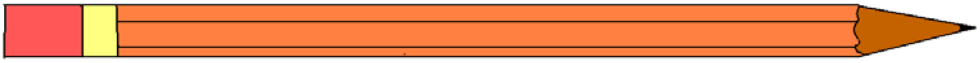

Estimate: about _____ paper clips Measure: about _____ paper clips

3.

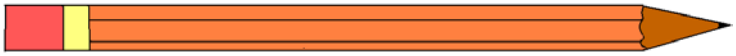

Estimate: about _____ paper clips Measure: about _____ paper clips

4.

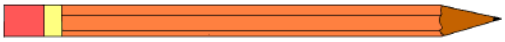

Estimate: about _____ paper clips Measure: about _____ paper clips

5.

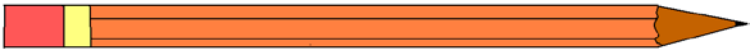

Estimate: about _____ paper clips Measure: about _____ paper clips

Copyright © freemathprogram.com All rights reserved.

Measurement

Skill 1- 25A

Nonstandard Units: Measuring with a 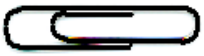 **.**

Directions: Use real objects. First, estimate how many paper clips long each object is. Then, use a paper clip to measure each object.

6. 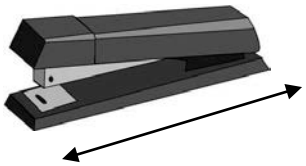 Estimate: about _____ paper clips Measure: about _____ paper clips	**7.** 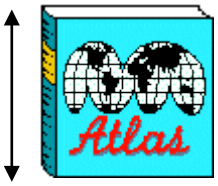 Estimate: about _____ paper clips Measure: about _____ paper clips
8. 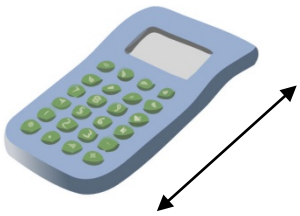 Estimate: about _____ paper clips Measure: about _____ paper clips	**9.** 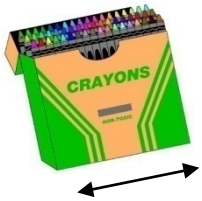 Estimate: about _____ paper clips Measure: about _____ paper clips
10. 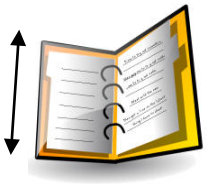 Estimate: about _____ paper clips Measure: about _____ paper clips	**11.** 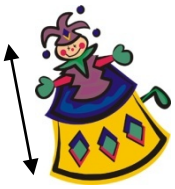 Estimate: about _____ paper clips Measure: about _____ paper clips

Copyright © freemathprogram.com All rights reserved.

Answer Key

Skill 1- 25A

These measurements are with a standard size metal paper clip. The plastic coated paper clips won't come out to an even number. Also, variations in computers and printers may cause varied results.

Pg 1

1. Measure: about 5 paper clips

2. Measure: about 4 paper clips

3. Measure: about 3 paper clips

4. Measure: about 2 paper clips

5. Measure: about 3 paper clips

Copyright © freemathprogram.com All rights reserved.